Circle the shapes that have $\frac{1}{2}$ shaded.

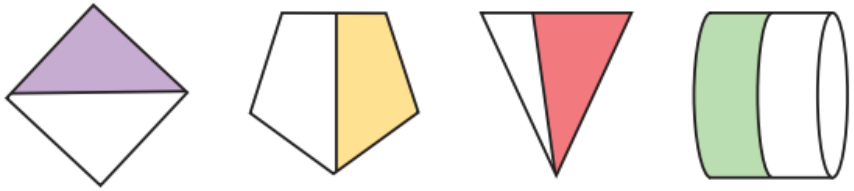

Tick the groups that have $\frac{1}{2}$ circled.

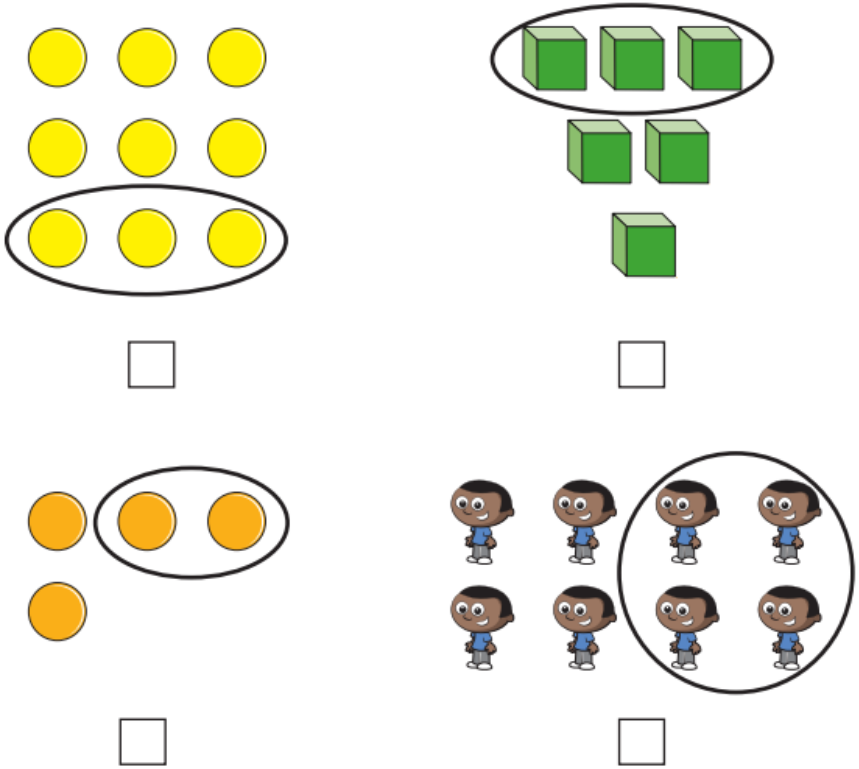

Circle the shapes that have $\frac{1}{2}$ shaded.

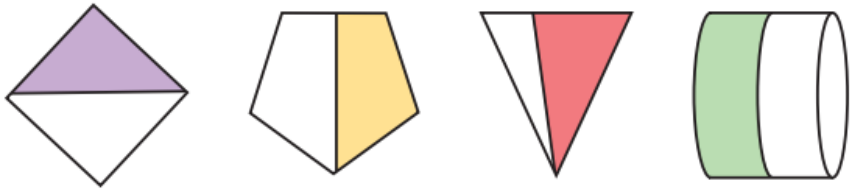

Tick the groups that have $\frac{1}{2}$ circled.

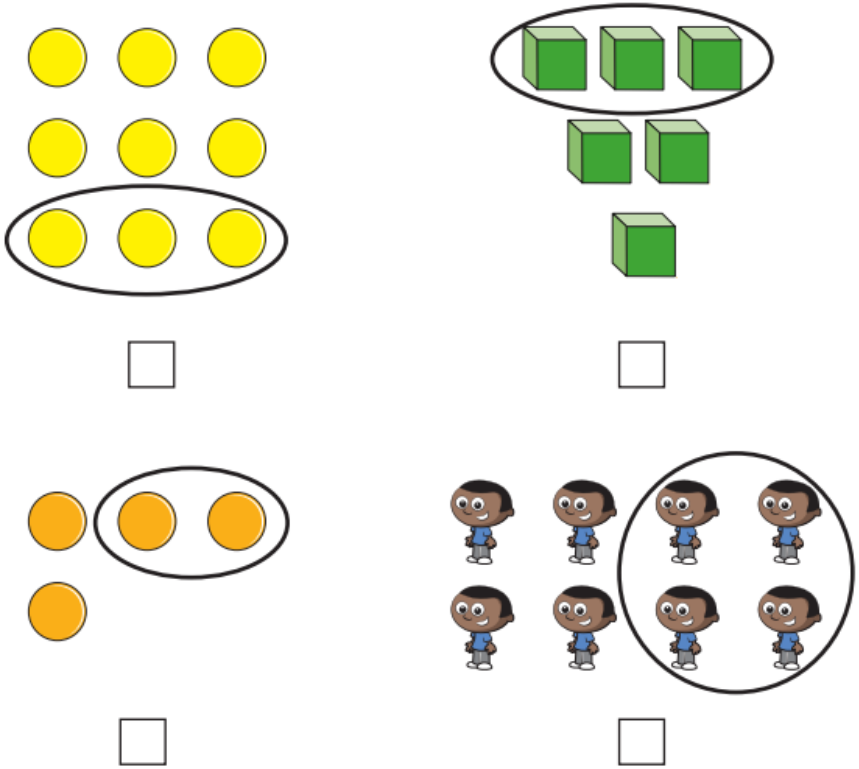

Shade the correct fraction. What do you notice?

$\frac{1}{2}$	$\frac{2}{4}$
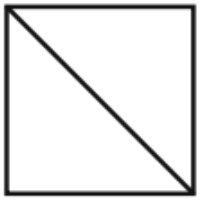	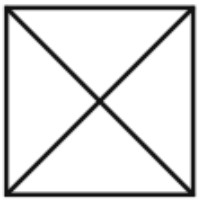
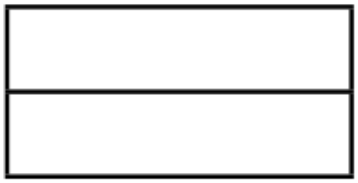	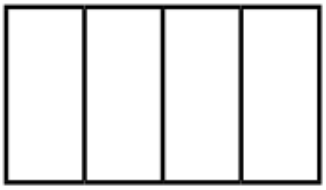
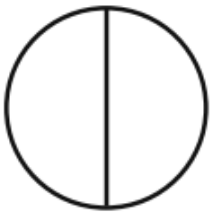	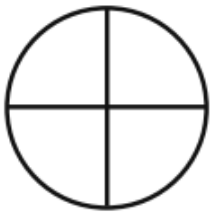

Shade the correct fraction. What do you notice?

$\frac{1}{2}$	$\frac{2}{4}$
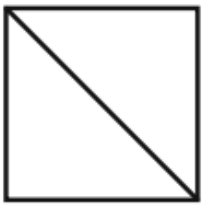	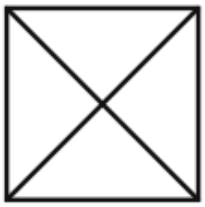
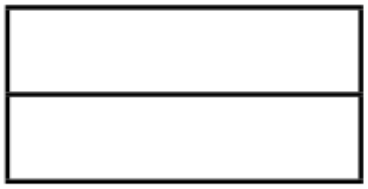	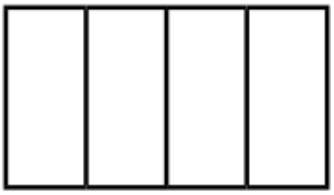
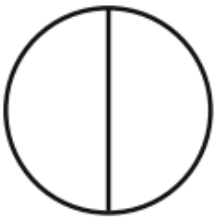	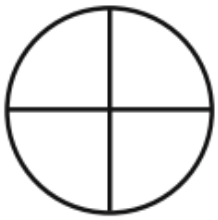

1. Find $\frac{1}{2}$ and $\frac{2}{4}$ of each of these shapes. What do you notice?

$\frac{1}{2}$ 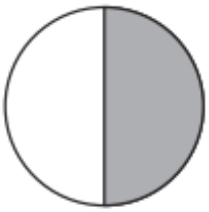	=	$\frac{2}{4}$ 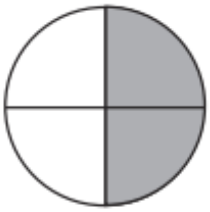
a. $\frac{1}{2}$ 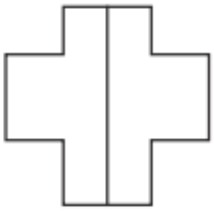	=	$\frac{2}{4}$ 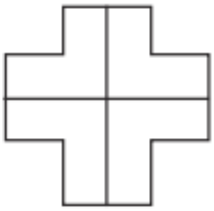
b. $\frac{1}{2}$ 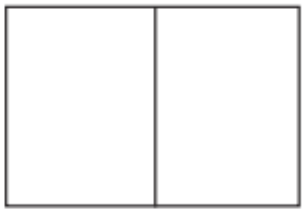	=	$\frac{2}{4}$ 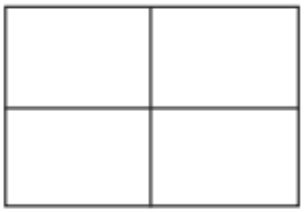
c. $\frac{1}{2}$ 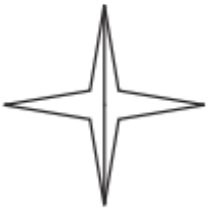	=	$\frac{2}{4}$ 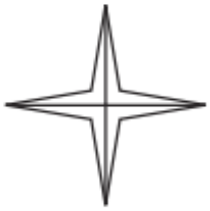
d. $\frac{1}{2}$ 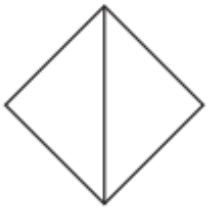	=	$\frac{2}{4}$ 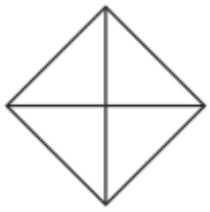

2.

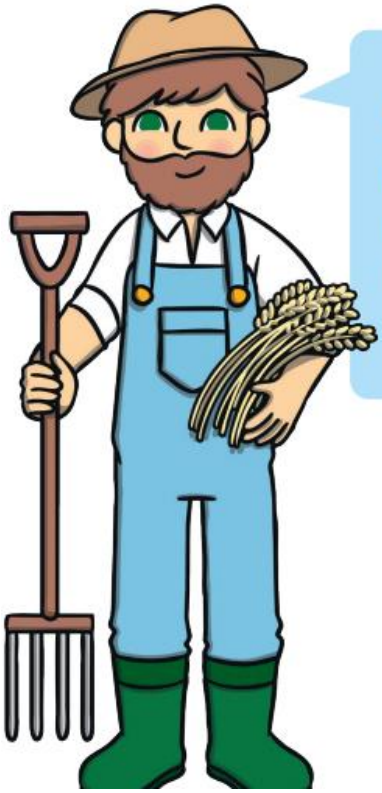

Find $\frac{1}{2}$ and $\frac{2}{4}$ of each of these shapes. What do you notice?

$\frac{1}{2}$ = **4**	● ● ○ ○ ● ● ○ ○	=	● ● ○ ○ ● ● ○ ○	$\frac{2}{4}$ = **4**
a. $\frac{1}{2}$ = ☐	○ ○ ○ ○	=	○ ○ ○ ○	$\frac{2}{4}$ = ☐
b. $\frac{1}{2}$ = ☐	○ ○ ○ ○ ○ ○ ○ ○ ○ ○ ○ ○	=	○ ○ ○ ○ ○ ○ ○ ○ ○ ○ ○ ○	$\frac{2}{4}$ = ☐
c. $\frac{1}{2}$ =	○ ○ ○ ○ ○ ○ ○ ○ ○ ○ ○ ○ ○ ○ ○ ○	=	○ ○ ○ ○ ○ ○ ○ ○ ○ ○ ○ ○ ○ ○ ○ ○	$\frac{2}{4}$ =

If I put $\frac{1}{2}$ of my cows in one field and $\frac{2}{4}$ of my cows in another, I'll have the same number of cows in each field.

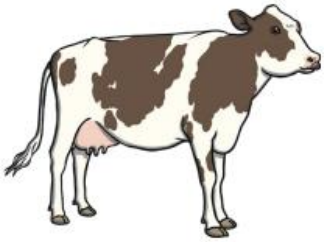

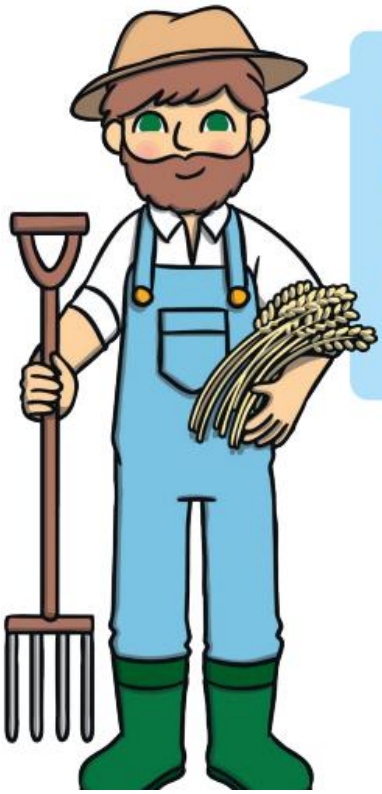

Is he correct? Prove it!

If I put $\frac{1}{2}$ of my cows in one field and $\frac{2}{4}$ of my cows in another, I'll have the same number of cows in each field.

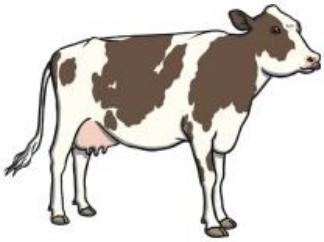

Is he correct? Prove it!